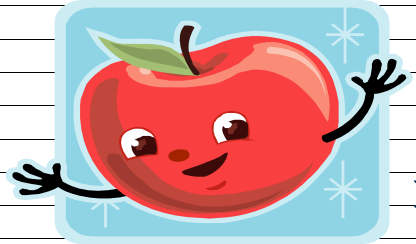

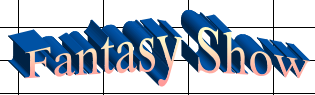

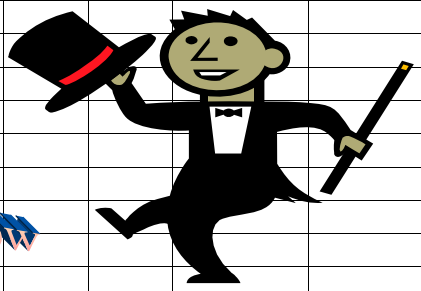

Mrs. Dieter drew a plan for her next fantasy show on December.
Look at the plan below and find the area for each section.

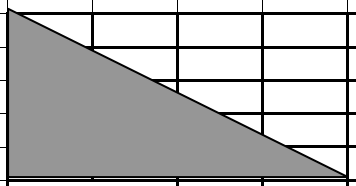

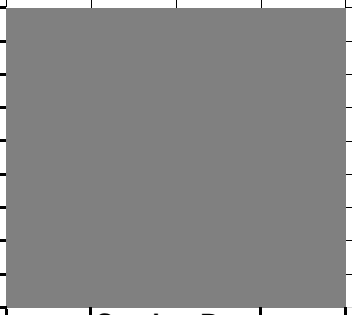

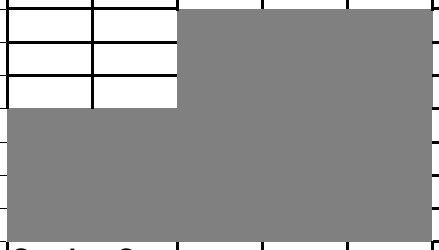

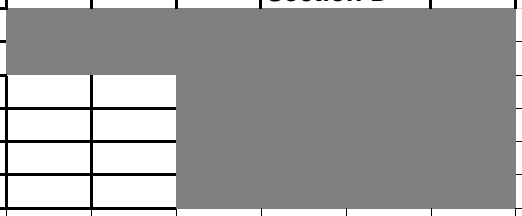

= 1 square inch

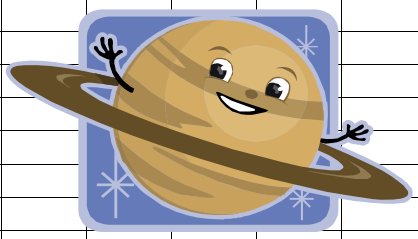